Predmeti in ogledalo

Naloga 1.

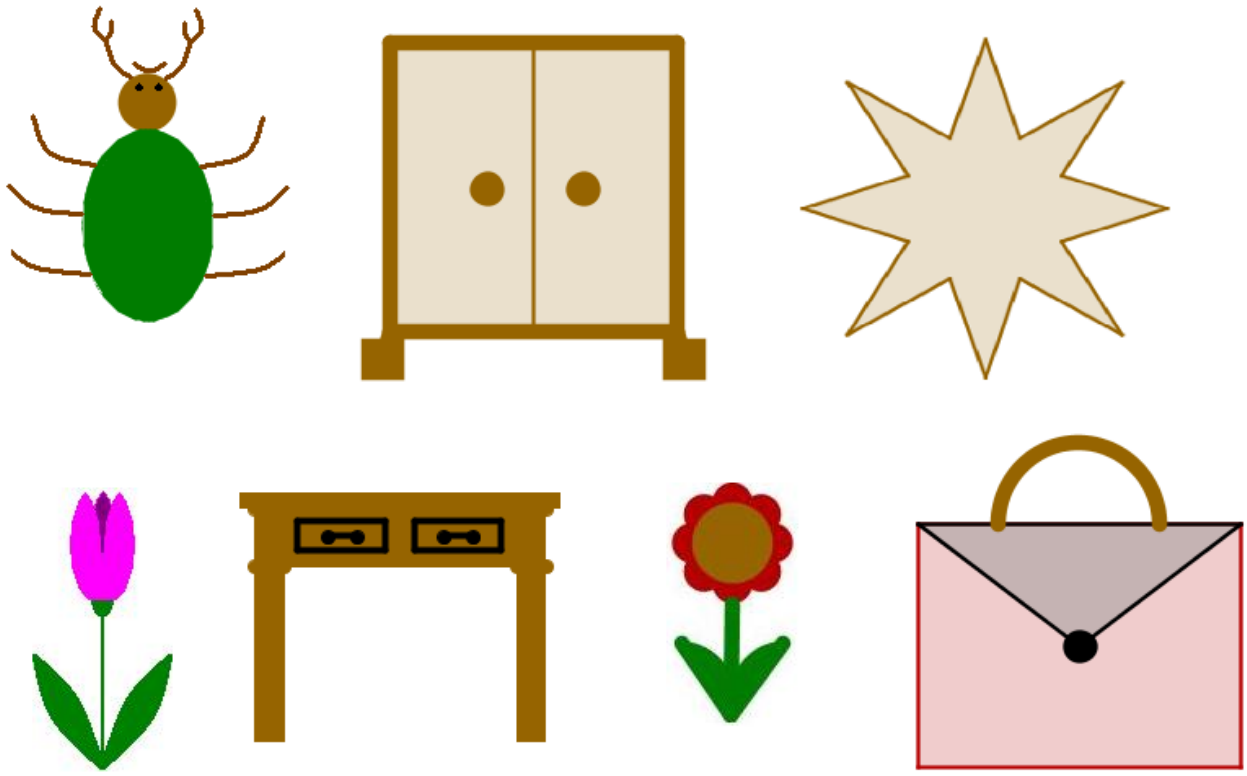

Predmetom nariši simetrale. Koliko simetral lahko narišeš zvezdi?

Naloga 2.

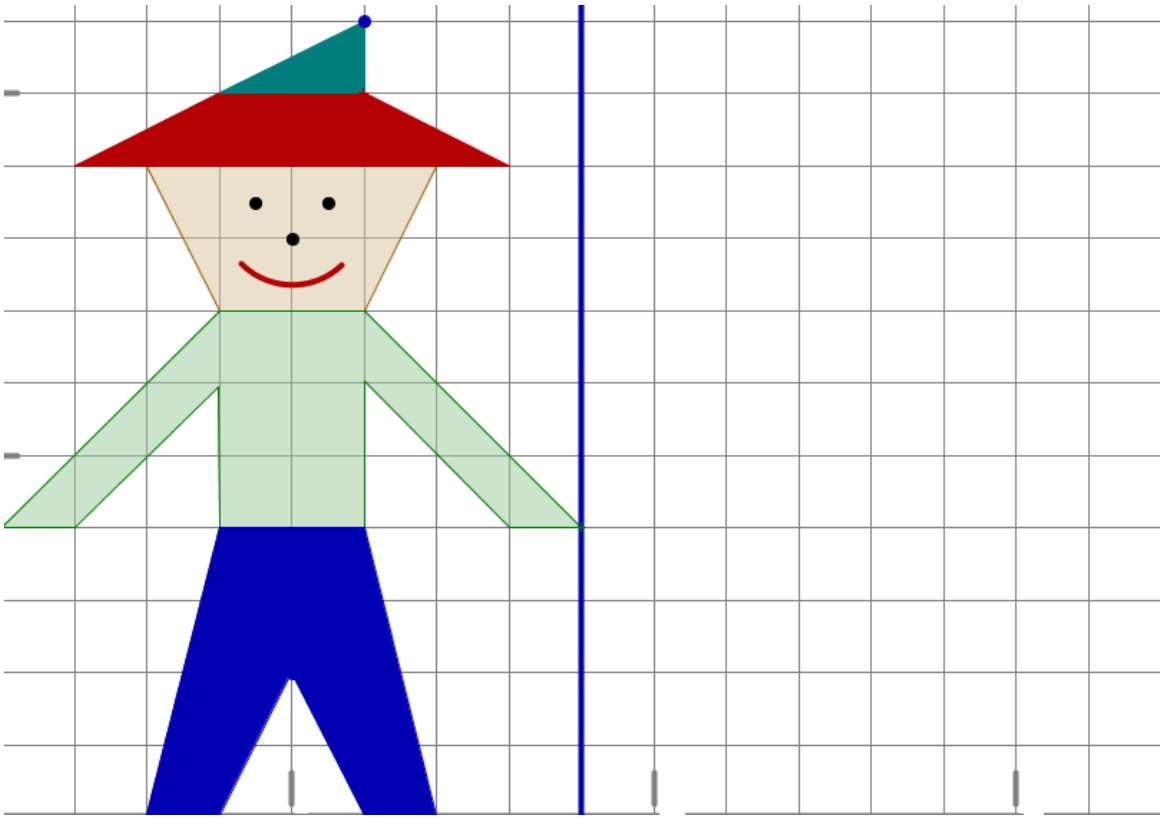

Prezrcali.

Izvedbo projekta e-um je omogočilo sofinanciranje Evropskega socialnega sklada in MŠŠ.

Naloga 1.

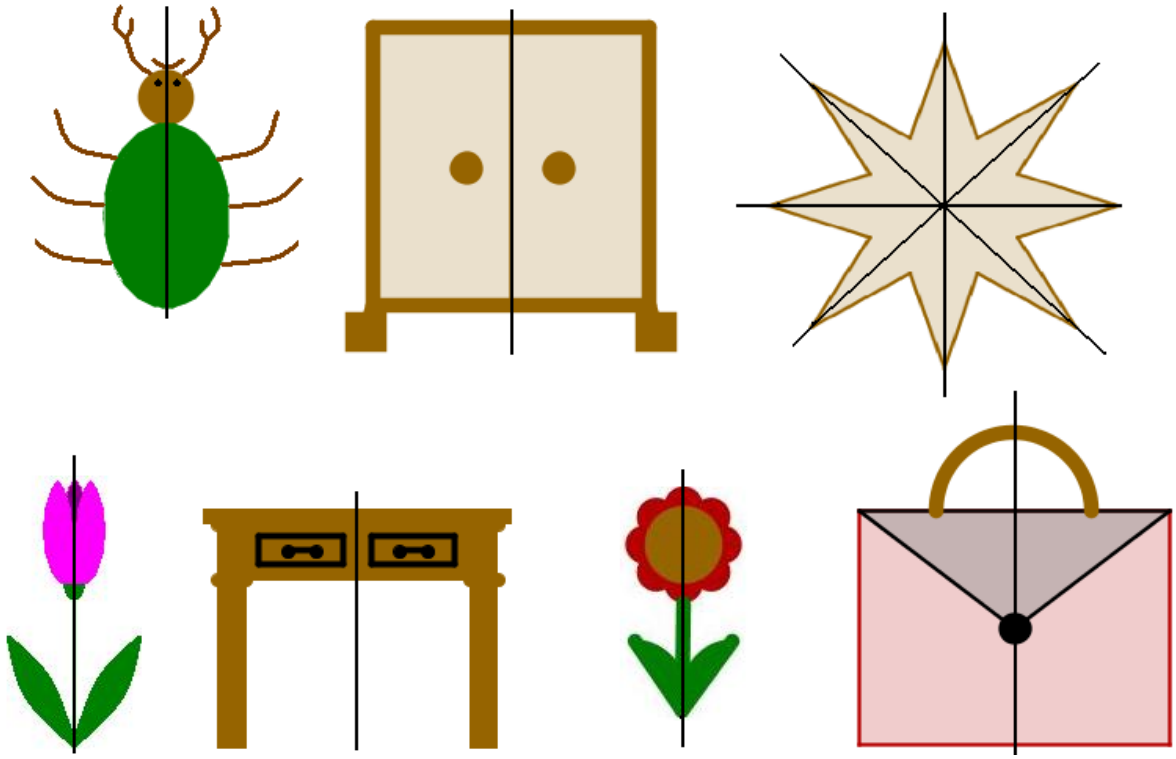

Zvezdi lahko narišemo štiri simetrale.

Naloga 2.

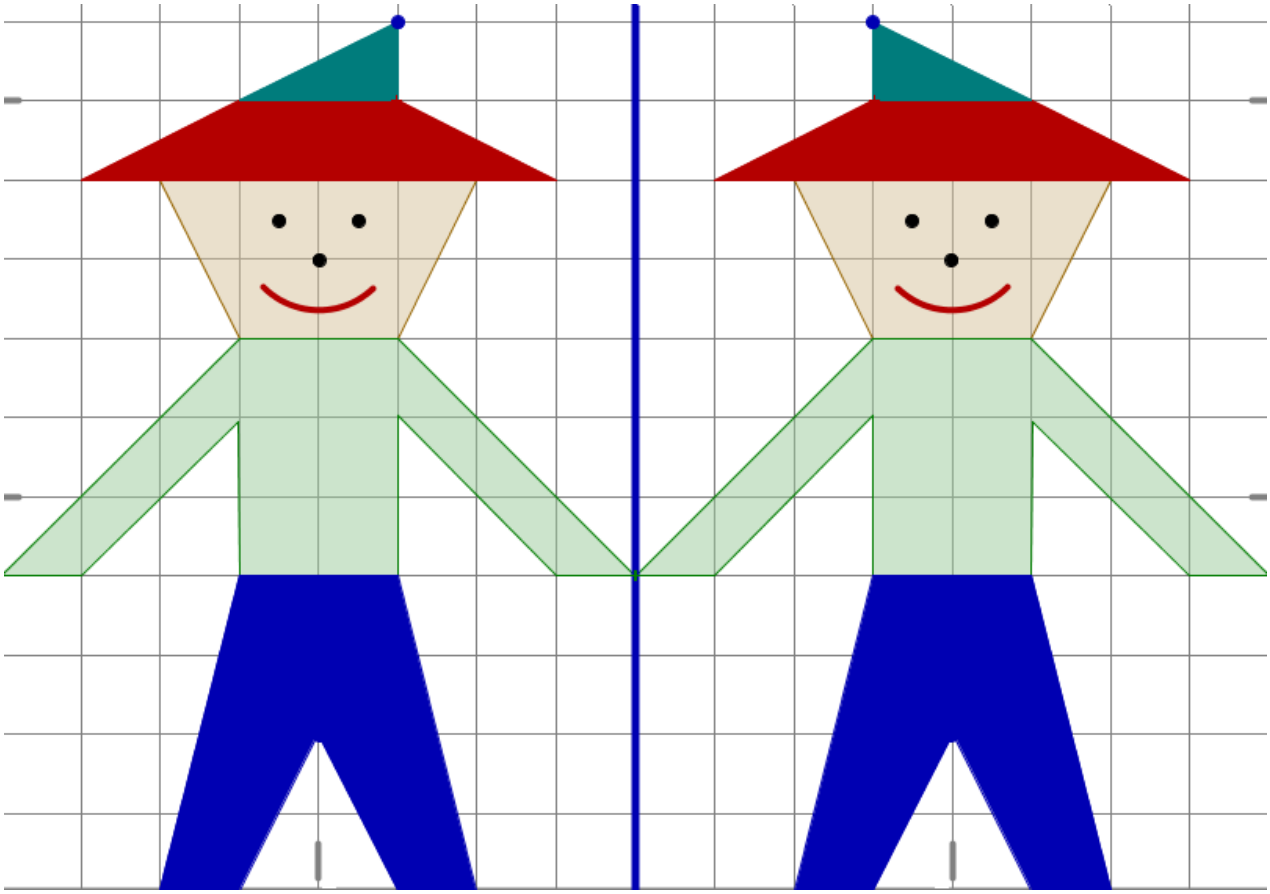

Izvedbo projekta e-um je omogočilo sofinanciranje Evropskega socialnega sklada in MŠŠ.